Year 2 Home Learning Pack

Autumn 1

Day 1 English

4 Year 2 Writing Prompts

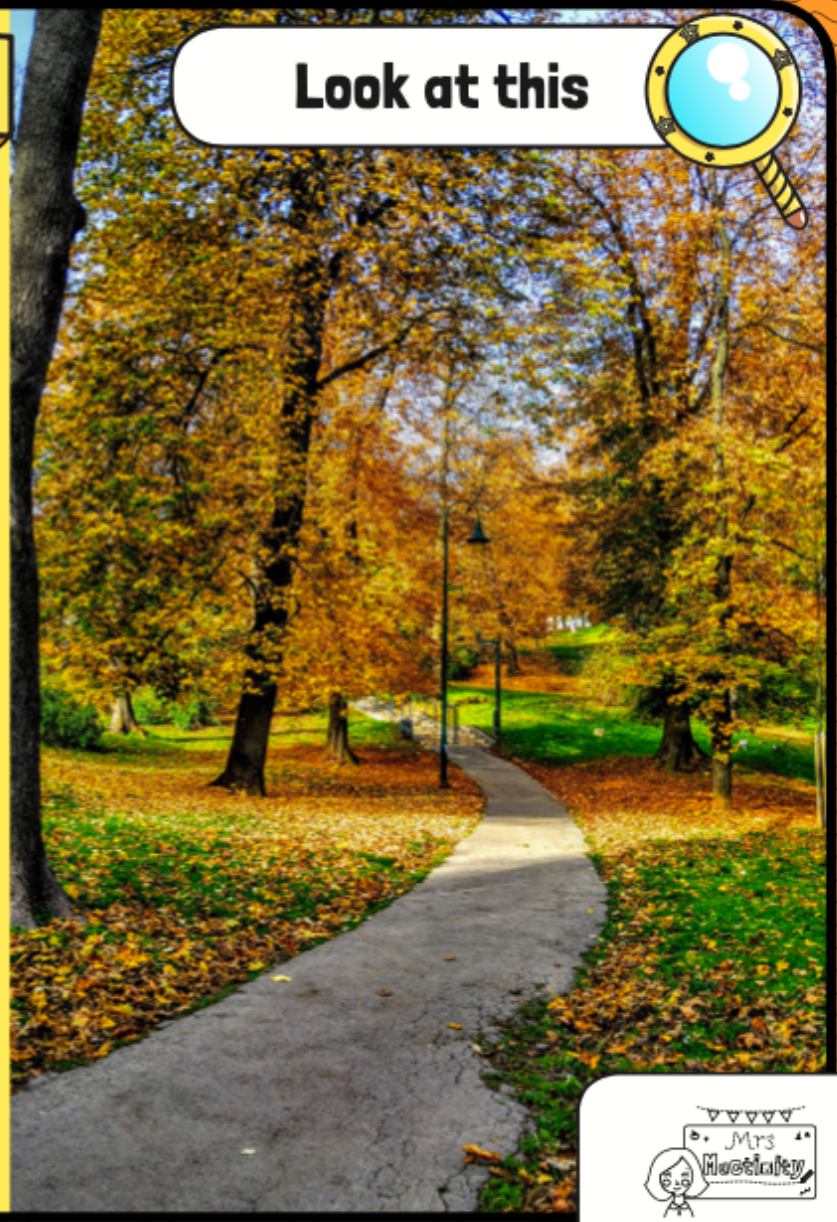

Write a poem about the sounds, smells and activities in the park.

Think about:

1. Who is the poem for?
2. How will this affect the words you use?
3. Will your poem rhyme?

Remember to use:

1. Interesting words.
2. Read your poem through, does it make sense?
3. Read your poem aloud to a friend, can they help you improve it?

Look at this

Mrs Mactivity
www.mrsmactivity.co.uk

Day 1 Maths

Let's complete these place value trees!

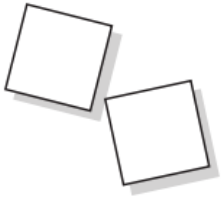

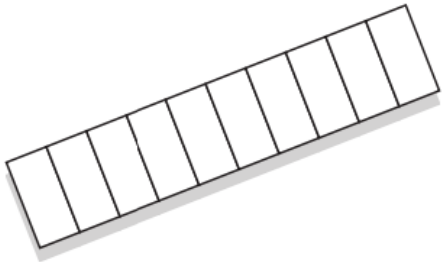

Name: _____

Date: _____

tens	ones

23 (20, 3)	14 (,)	32 (,)	27 (,)
45 (,)	63 (,)	18 (,)	56 (,)

Day 2 English

3 Year 2 Writing Prompts

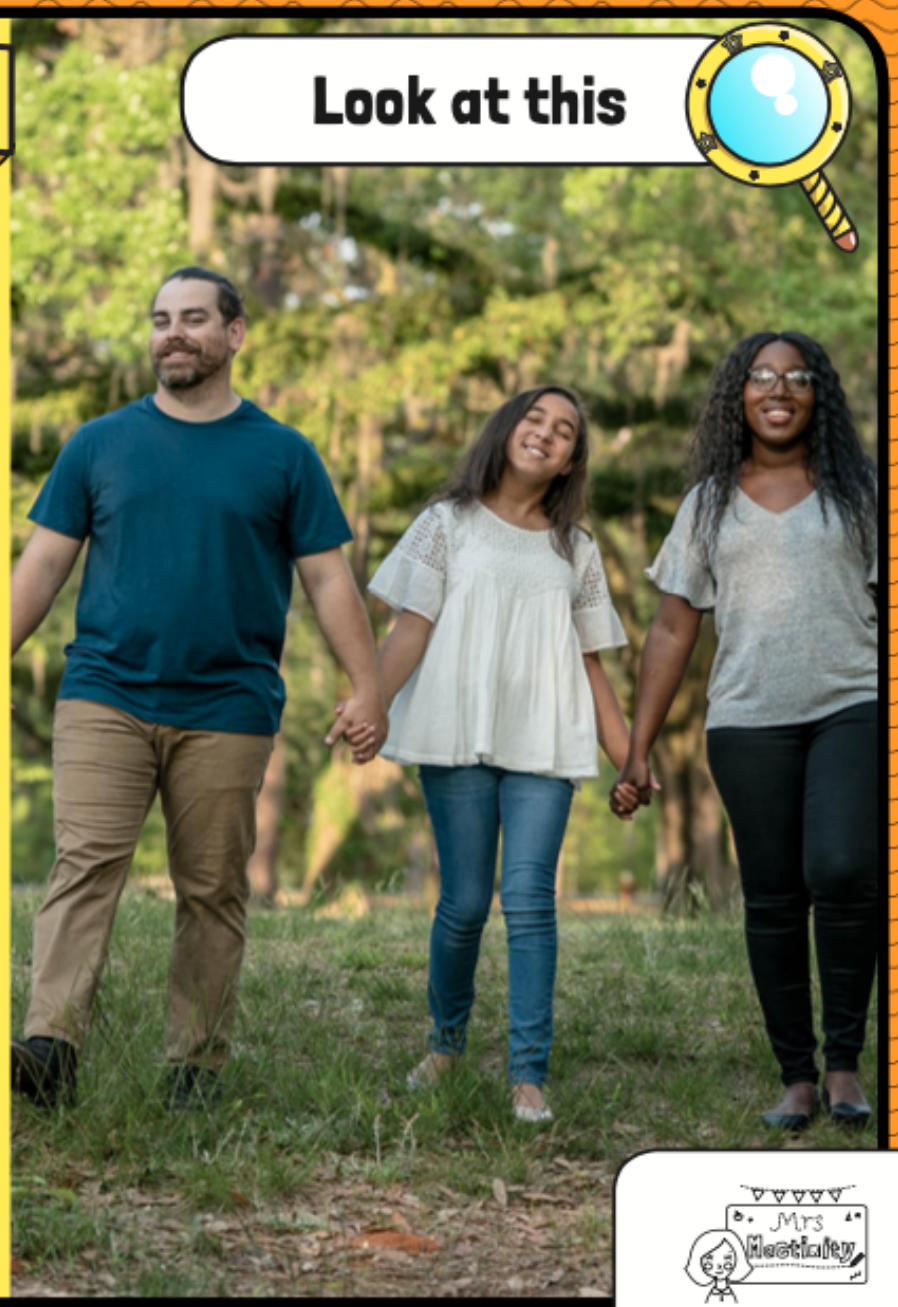

Imagine you are a member of this family but not in the photo.

Write a letter to the family.

Think about:

1. Why aren't you there? Have you all fallen out? Why?
2. Who are the members of the family?
3. Who are you close to?
4. What would you like to say to your own family?
5. What is important about family?

Remember to use:

1. The correct layout for a letter.
2. Capital letters for names.
3. "and" to join clauses.

Look at this

Mrs Mactivity
www.mrsmactivity.co.uk

Day 2 Maths

Name: _____ **Date:** _____

Let's complete these place value puzzles!

12	
Tens	Ones

15	
Tens	Ones

14	
Tens	Ones

19	
Tens	Ones

18	
Tens	Ones

13	
Tens	Ones

Almost there! Keeping going, you're doing great!

16	
Tens	Ones

20	
Tens	Ones

17	
Tens	Ones

11	
Tens	Ones

Day 3 English

6 Year 2 Writing Prompts

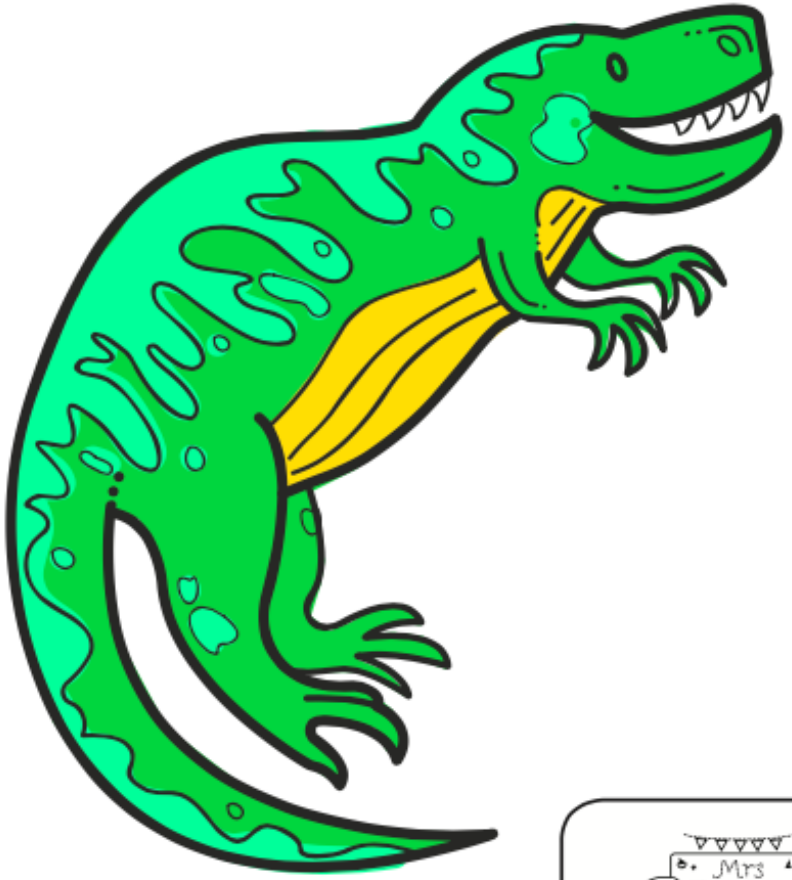

Write a news paper article about finding a real live dinosaur in the school playground.

Think about:

1. Did the dinosaur hatch out of an egg?
2. Who found it?
3. What happened when everyone found out?

Remember to use:

1. The correct layout of a newspaper.
2. What/why/how/when/who/why?
3. Pictures.

Look at this

Mrs Mactivity
www.mrsmactivity.co.uk

Day 3 Maths

Let's complete these place value puzzles!

89	
Tens	Ones

68	
Tens	Ones

44	
Tens	Ones

49	
Tens	Ones

31	
Tens	Ones

74	
Tens	Ones

Almost there! Keeping going, you're doing great!

54	
Tens	Ones

58	
Tens	Ones

65	
Tens	Ones

99	
Tens	Ones

Day 4 English

2 Year 2 Writing Prompts

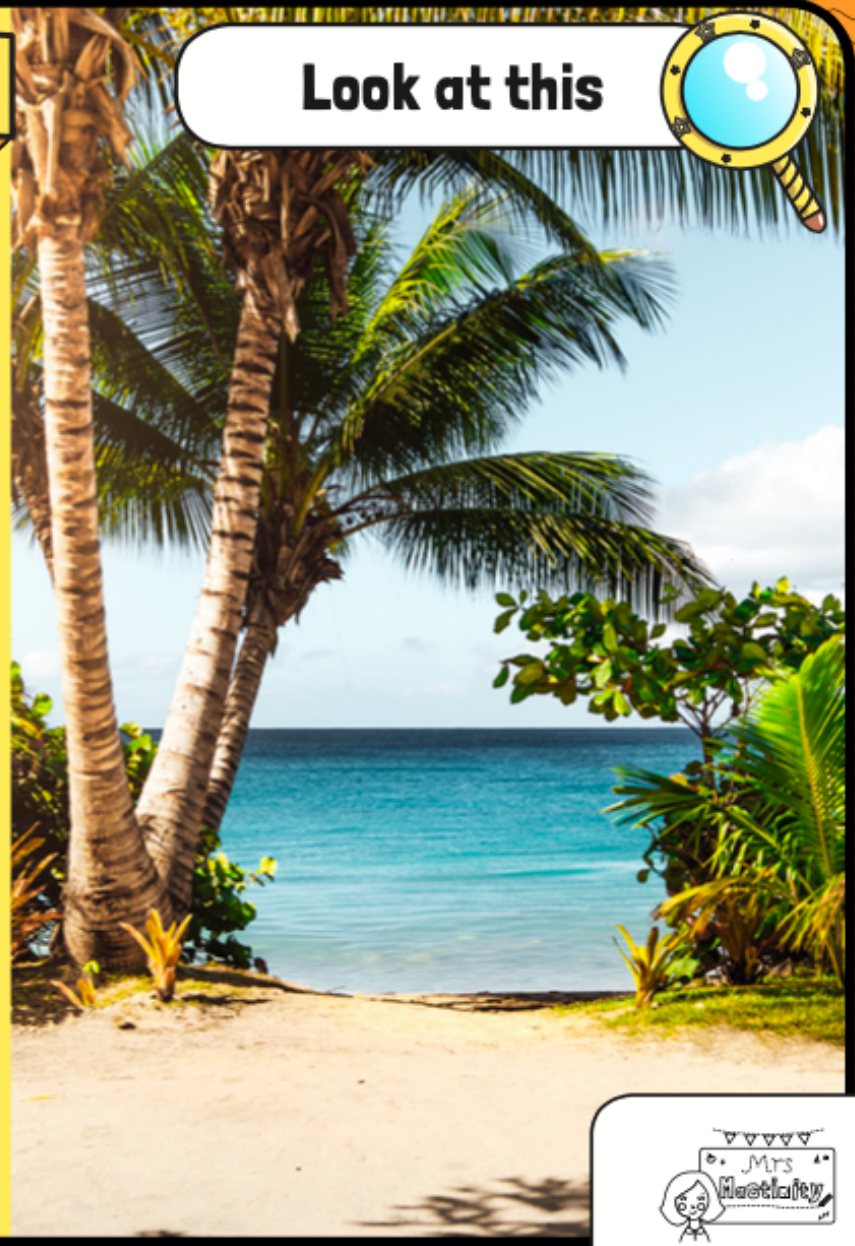

Write a story called "The worst ever holiday".

Think about:

1. Where is the beach?
2. Who is on the holiday?
3. What makes it the worst holiday?

Remember to use:

1. Capital letters.
2. Full stops.
3. Speech marks.

Look at this

Mrs Mactivity
www.mrsmactivity.co.uk

Day 4 Maths

Match.

59	●	●	8 tens and 3 ones
20	●	●	50 + 9
92	●	●	30 + 7
83	●	●	2 tens
49	●	●	9 tens and 2 ones
37	●	●	forty-nine

Day 5 English

1 Year 2 Writing Prompts

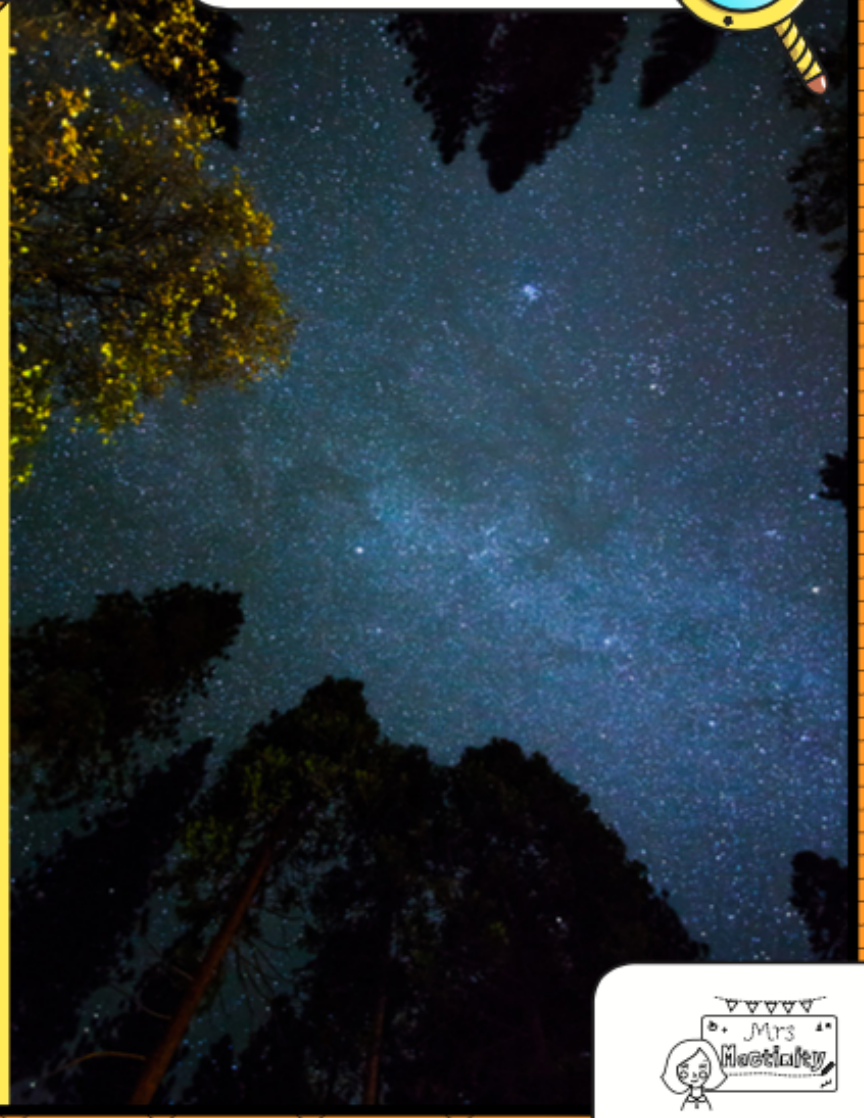

Write a story called "The girl from the sky".

Think about:

1. Who is the girl, where does she come from?
2. Does she have family?
3. Where are they? how does she get home?

Remember to use:

1. Capital letters.
2. Full stops.
3. Interesting adjectives

Look at this

Mrs Mactivity
www.mrsmactivity.co.uk

Day 5 Maths

Fill in the blanks.

56

(a) The value of the digit 5 is _____.

(b) The value of the digit 6 is _____.

(c) The digit 5 is in the _____ place.

(d) The digit 6 is in the _____ place.

Compare the numbers.

43 **81** **65** **50**

(a) _____ is the smallest.

(b) _____ is the greatest.

(c) Arrange the numbers from the smallest to the greatest.

_____ , _____ , _____ , _____

Day 6 English

Year 2 – Common Exception Words

Handwriting Practice

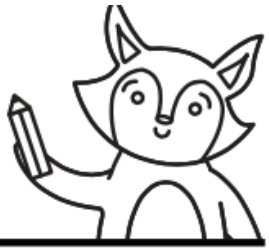

Example	Trace	Your handwriting
after	after	
again	again	
any	any	
bath	bath	
beautiful	beautiful	
because	because	
behind	behind	
both	both	
break	break	
busy	busy	
child	child	
children	children	
Christmas	Christmas	
class	class	
climb	climb	
clothes	clothes	
cold	cold	
could	could	
door	door	

Day 6 Maths

Fill in the blanks.

(a) 1 more than 11 is ☐.

(b) 3 less than 57 is ☐.

(c) 2 more than 39 is ☐.

(d) 5 less than 34 is ☐.

(e) 10 more than 40 is ☐.

(f) 20 less than 70 is ☐.

Complete the number patterns.

(a) ☐, 67, 62, 57, ☐, 47, 42

(b) ☐, ☐, 50, 60, 70, 80, 90

(c) 99, 96, ☐, 90, ☐, 84, 81

(d) 21, ☐, 25, 27, 29, ☐, 33

(e) 65, 60, ☐, 50, 45, 40, ☐

Day 7 English

Javan Rhinos

Rhinos, or rhinoceroses, are found in various places around the world. They are mostly found in Africa and Asia, as they need warm weather to survive.

About Javan Rhinos

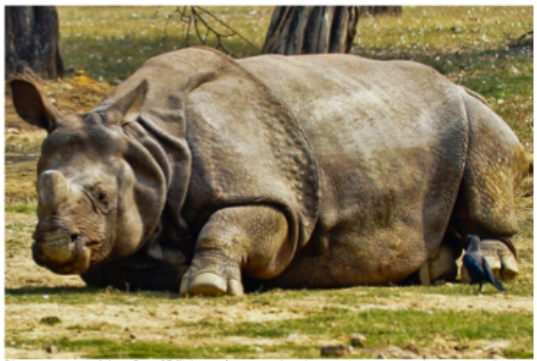

Javan rhinos live in Malaysia and Indonesia. They are often found in rainforests or by the side of swamps as they are most comfortable in a hot, moist environment. Rhinos mostly eat plants and fruits which have fallen from trees. This means that they are herbivores. As they live in Malaysia and Indonesia and the temperatures can get very high, Javan rhinos find shade and sleep through the hottest part of the day. When the temperatures have cooled, they will set out to find food. Javan rhinos are a lot like other rhinos, however, they are a lot smaller. They are covered in a thick, tough skin and have a horn at the end of their nose. Their horn is much smaller than the horns on African rhinos.

Photo courtesy of AntoGros (@flickr.com) - granted under creative commons licence - attribution

An Endangered Species

Javan rhinos can live between 30 and 40 years, although many are hunted and killed before they become adults. They have been hunted for their horns, which people believe can be used in medicines. Only male Javan rhinos grow a horn, so the horns are very valuable. These animals are very close to becoming extinct, which means none will be left.

Javan Rhinos - Questions

1. Where can rhinos mostly be found?

_____

2. What is a 'herbivore?'

_____

3. What do rhinos do in the hottest part of the day?

_____

4. Which words describe a Javan rhino's skin?

_____

5. How long can Javan rhinos live?

_____

6. What does 'extinct' mean?

_____

7. Why do people hunt rhinos for their horns?

_____

8. What do you think we could do to protect the Javan rhinos?

_____

_____

_____

Day 7 Maths

Complete the addition and subtraction below.

(a)

	tens	ones
	3	5
+	5	6

(b)

	tens	ones
	8	9
−	2	5

(c)

	tens	ones
	2	5
+	4	8

(d)

	tens	ones
	6	3
−	3	5

(e)

	tens	ones
	3	5
+	2	5

(f)

	tens	ones
	7	1
−	5	6

Day 8 English

Section 1

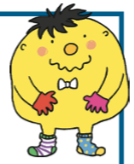

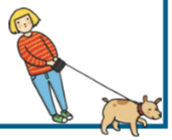

Oops! Mr Whoops has made THREE punctuation mistakes in his sentence. Can you underline the words that should start with a capital letter?

On monday, elena walked her dog along the beach in exmouth.

Section 2

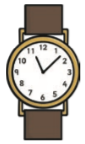

Add either ? or ! to complete these sentences.

What time is it now

How are you

Section 3

Write the plural of this word by adding the correct suffix '-s' or '-es':

table 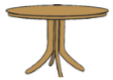

one table

four_____

fox 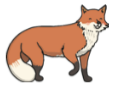

one fox

three_____

Section 4

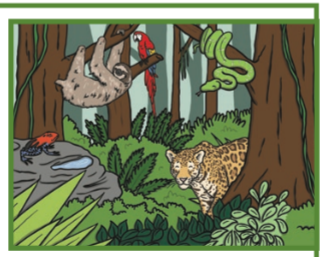

Describe two of the animals you can see.

_____

_____

_____

Section 5

Spell the days of the week.

Monday,

T_____,

Wednesday,

Th_____,

F_____,

S_____,

Sunday.

Section 6

Use numbers 1-4 to put these sentences in order to make a short story. 1 has been done for you.

Afterwards, she went outside and cycled to the park with her friends. ◯

Selma woke up one hot sunny day. (1)

Once she was changed, she had some tasty cereal for breakfast. ◯

She got dressed into blue shorts and a yellow t-shirt. ◯

Day 8 Maths

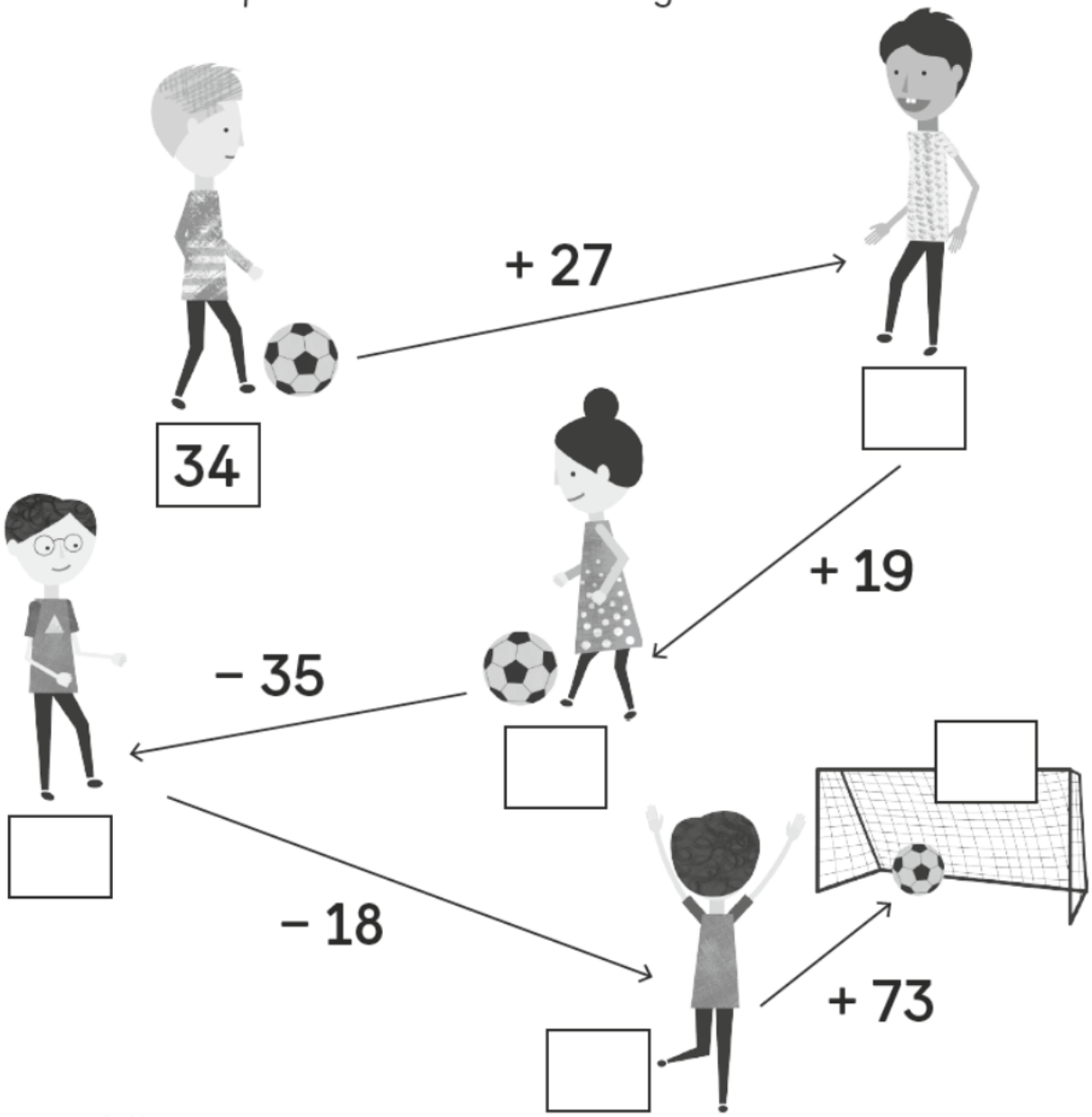

Complete the addition and subtraction by writing the correct answer in each box to help the children score their goal.

Add the following three numbers.

(a) 5 + 5 + 5 = ☐

(b) 2 + 3 + 7 = ☐

(c) 3 + 3 + 8 = ☐

(d) 10 + 9 + 4 = ☐

(e) 5 + 2 + 9 = ☐

(f) 3 + 8 + 8 = ☐

Mary Seacole

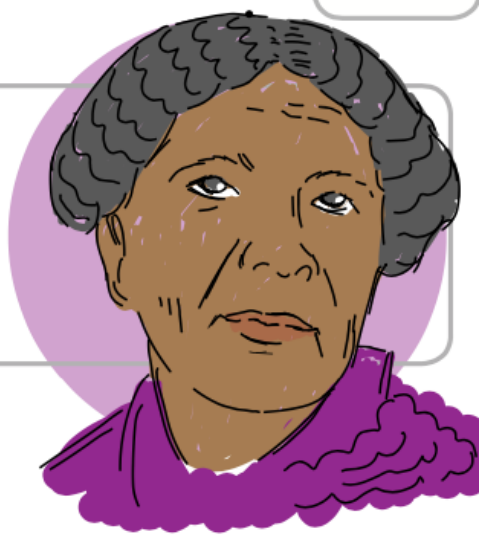

Mary Seacole (1805–1881) was born in Jamaica but moved to England. She wanted to help the soldiers who were fighting in the Crimean War but the government said no. She raised the money herself and went anyway. She helped many wounded soldiers.

1. What can you learn from Mary Seacole?

2. Why do you think she felt so strongly about helping others?

3. How could you help others in the things you do every day?

4. How could you make a difference to other people in your life?

5. Research Mary Seacole. What do you think are the most interesting things about her?

Day 9 Maths

Add.

(a)

	tens	ones
	2	7
+	1	5

(b)

	tens	ones
	2	6
+	3	6

(c)

	tens	ones
	5	7
+	2	3

(d)

	tens	ones
	1	8
+	4	5

Subtract.

(a)

	tens	ones
	4	4
−	1	6

(b)

	tens	ones
	6	1
−	2	7

(c)

	tens	ones
	7	3
−	3	6

(d)

	tens	ones
	5	4
−	4	5

Day 10 English

7 Year 2 Writing Prompts

Write a diary entry about getting your first pet.

Think about:

1. What animal you've got.
2. Why you wanted it.
3. What you're going to call it.
4. What you feel about it.

Remember to use:

1. The correct layout of a diary.
2. The first person.
3. The past tense.

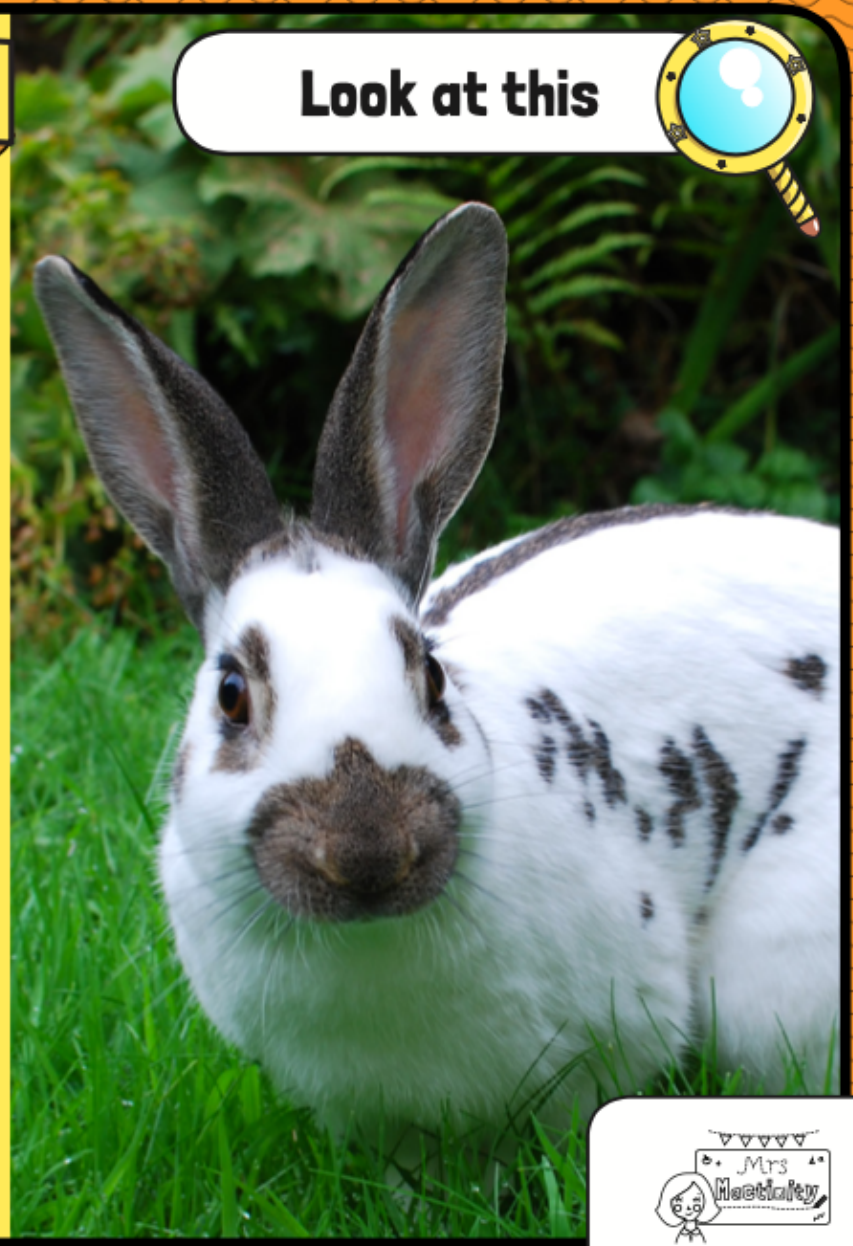

Look at this

Mrs Mactivity
www.mrsmactivity.co.uk

Day 10 Maths

Complete the multiplication wheels below. Multiply the number in the middle by the number next to it, write your answer in the empty space beside it.

1.

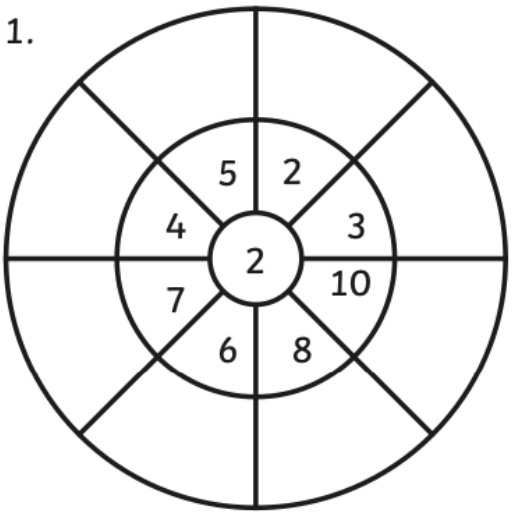

2.

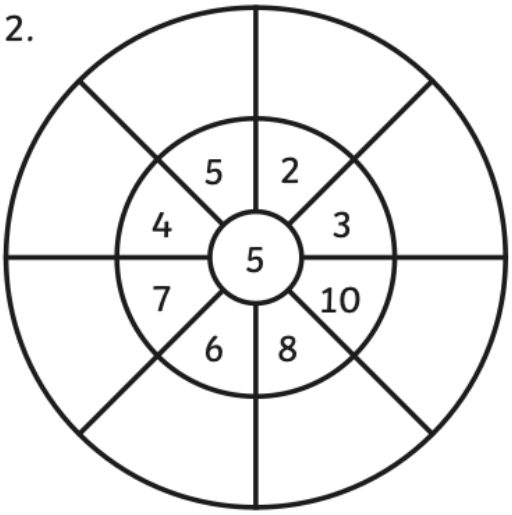

3.

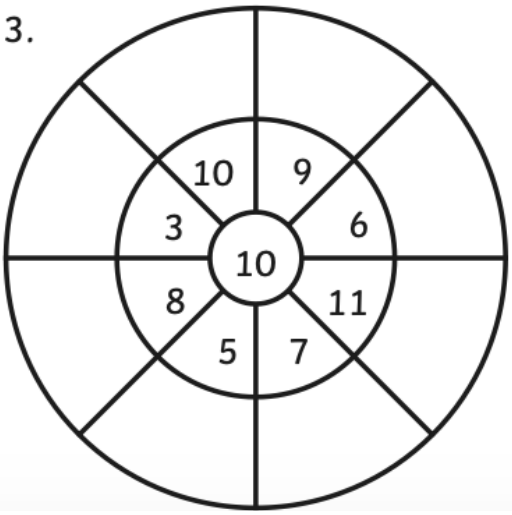

4.

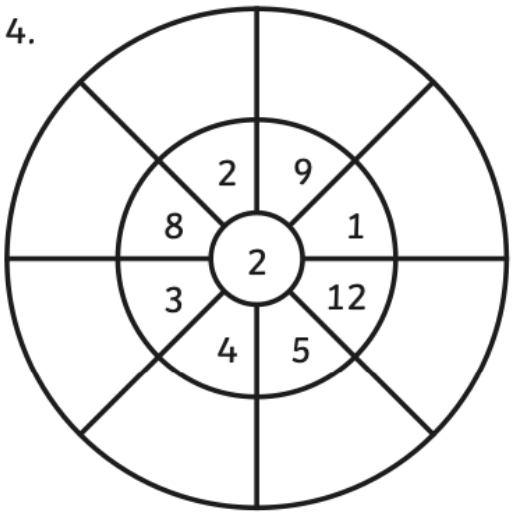

5.

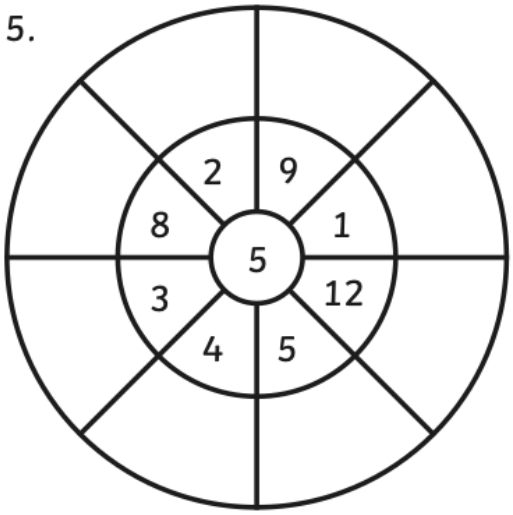

6.

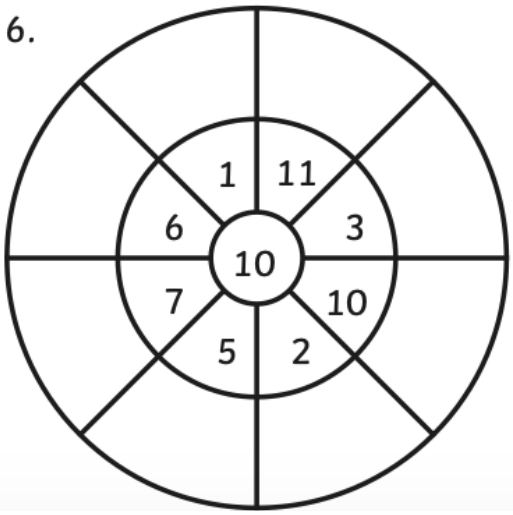